Name _____

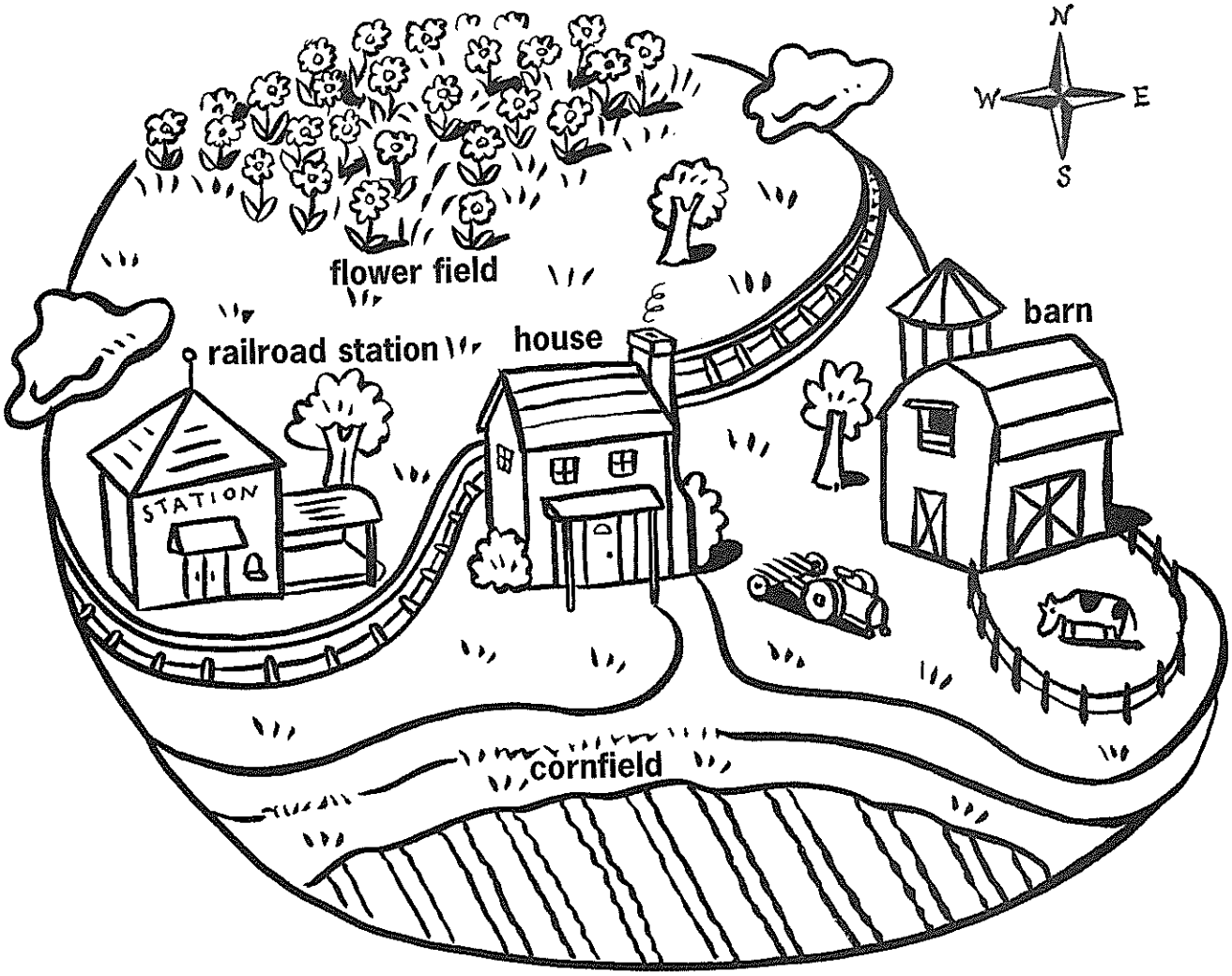

▶ **Study the map, graph, and diagram. Then answer the questions about each.**

1. If you were driving to the house from the railroad station, would you be traveling north, south, east, or west? _____
2. If you left the barn and wanted to go to the house, would you walk north, south, east, or west? _____
3. If you were at the house and wanted to go to the flower field, would you walk north, south, east, or west? _____
4. Is the cornfield north or south of the flower field? _____

Name _____



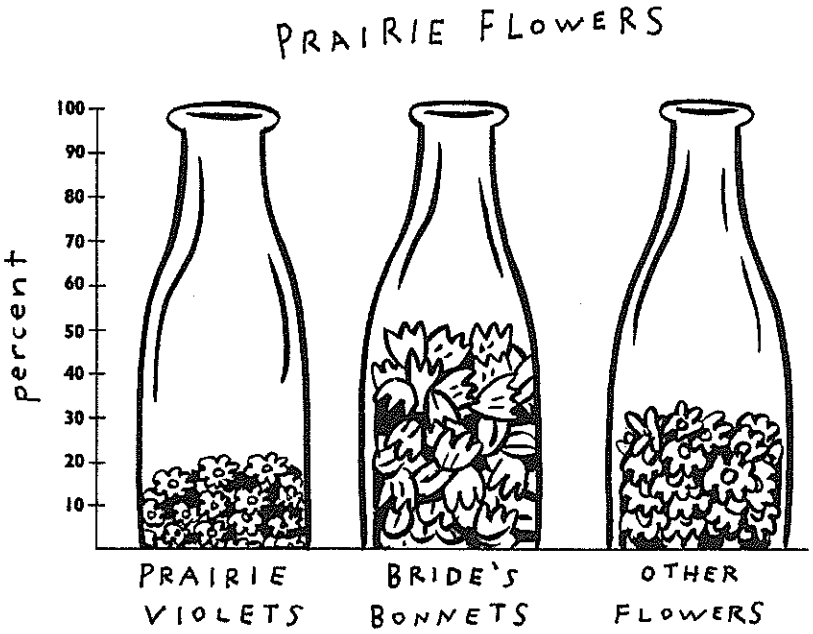


**5.** About what percent of the prairie flowers are prairie violets?

_____

**6.** About what percent of the prairie flowers are neither prairie violets nor bride's bonnets? _____

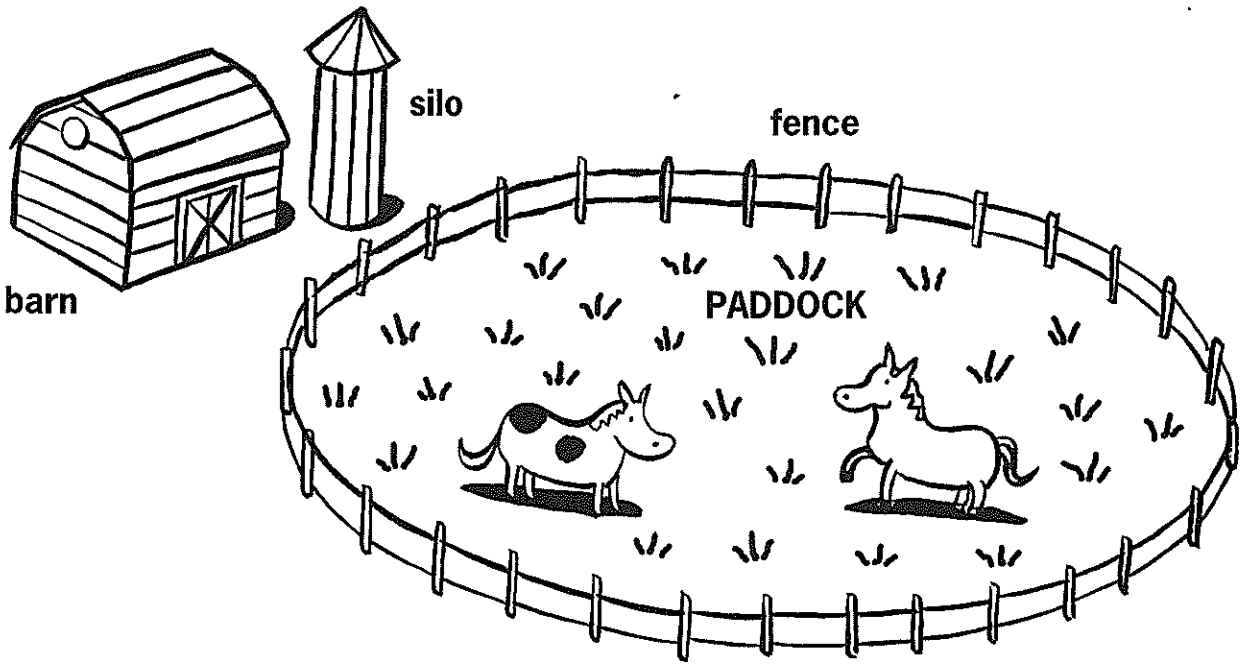


**7.** What do you call the part of the paddock that keeps the horses from running away? _____

**8.** Where would the horses run in order to escape a rainstorm? _____

© Harcourt