Flps Name

Leopards Science Final Exam Date

Directions: Draw a line with a blue crayon to match the tool name to the tool.

1.Measuring Cups	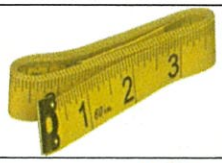
2.Tape measure	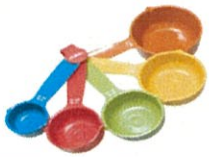
3.Magnifying glass	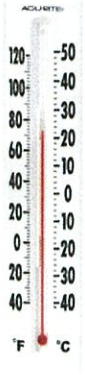
4.Thermometer	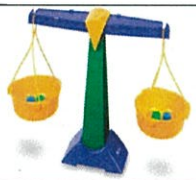
5.Balance	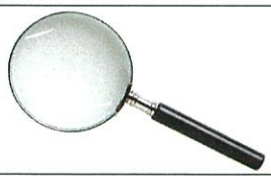

What kinds of body coverings can animals have?

Draw and label a wild and domestic animal.

Draw and label the life cycle of a butterfly.

Name three ways things can move.

Name: _____

States of Matter

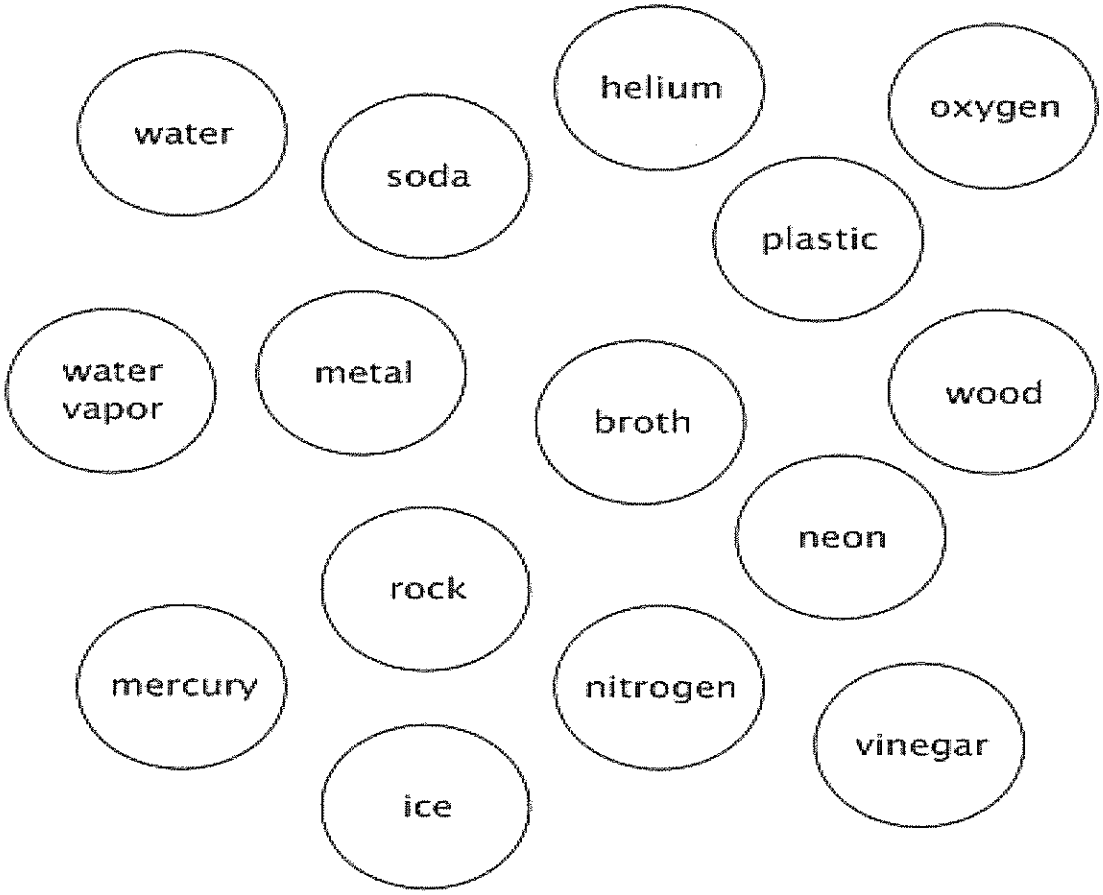

Directions: Color the molecules with the correct color for each state of matter.

gases: red liquid: blue solid: green

©www.HaveFunTeaching.com

K5 Learning

Push or pull

Kindergarten Science Worksheet

Circle the correct answer.

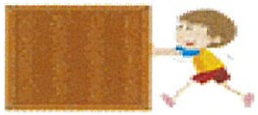	push	pull
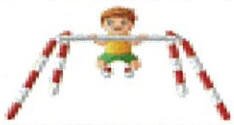	push	pull
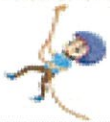	push	pull
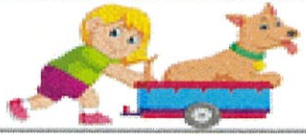	push	pull
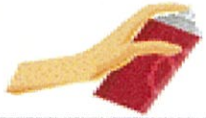	push	pull
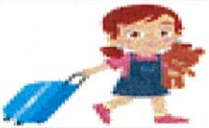	push	pull

© www.k5learning.com

Name: _____

Living Things

Directions: What is a living thing? Think about the characteristics of a living thing. Write the living and non-living things on the lines provided into the proper columns. Discuss why you sorted the way you did.

Note: Living things grow, breathe, use energy, and adapt to the environment.

Living Things	Non-Living Things
_____	_____
_____	_____
_____	_____
_____	_____
_____	_____

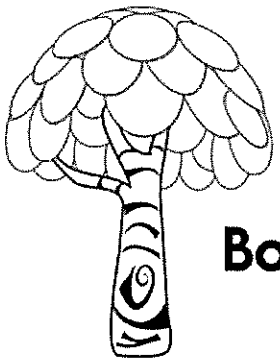

Car Tree Sock

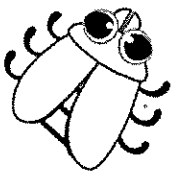

Boy Rock Fire

Dog Pot Apple Bug

Name : _____

Parts of a Plant

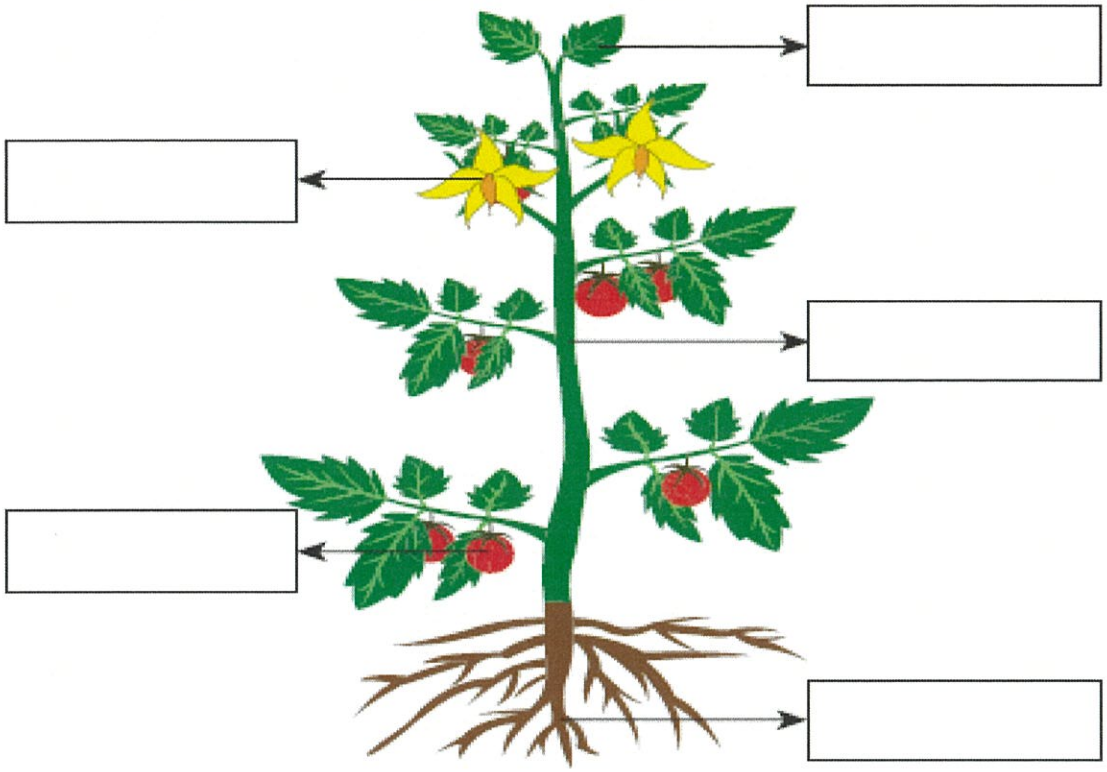

Label the parts of the plant using the word bank.

root	flower	leaf	fruit	stem

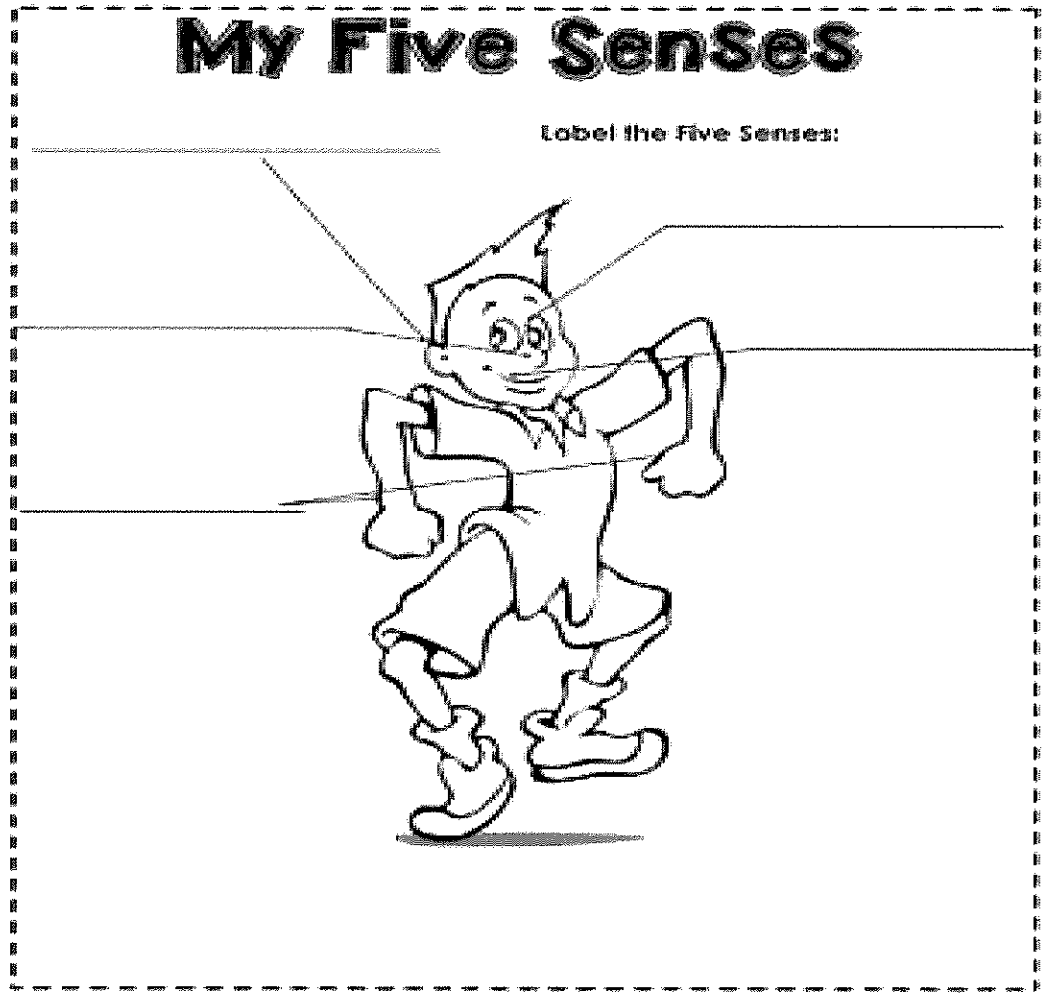

Directions: Match and label the senses in the box to its body part in the picture.

touch	smell	taste	hear	see